Pacing exercise

Firing solution #1

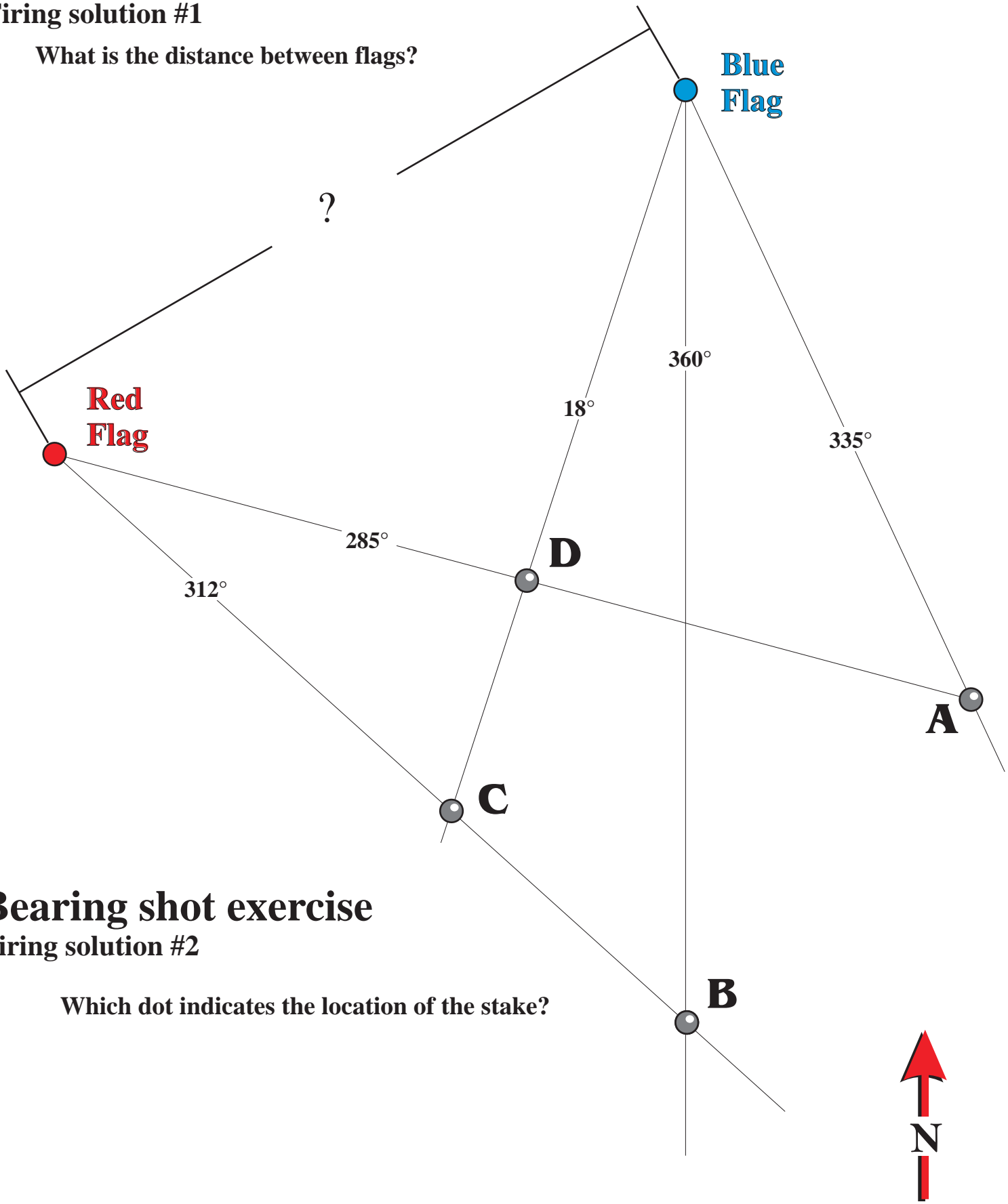

What is the distance between flags?

Bearing shot exercise

Firing solution #2

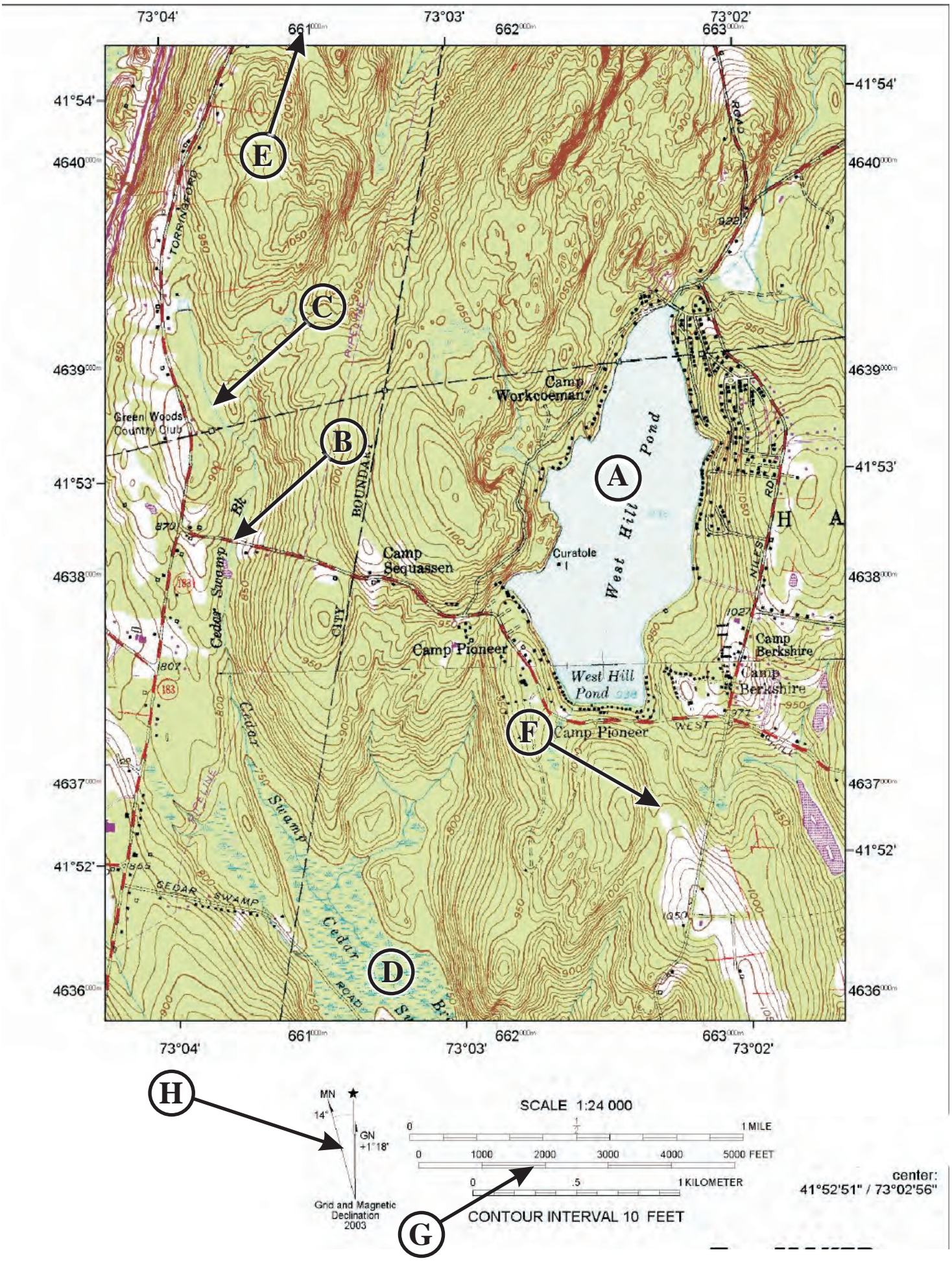

Which dot indicates the location of the stake?

73°04'
73°03'
73°02'
661
662
663
41°54'
41°53'
41°52'
4640
4639
4638
4637
4636
E
C
B
A
F
D
H
G
Green Woods Country Club
Camp Workcoeman
West Hill Pond
Curatole
Camp Sequassen
Camp Pioneer
Camp Berkshire
Cedar Swamp
Cedar Swamp Br
CITY BOUNDARY
TORRINGFORD
NILES HILL RD
WEST HILL
CEDAR SWAMP
MN
14°
GN
+1°18'
Grid and Magnetic Declination 2003
SCALE 1:24 000
0
1 MILE
0
1000
2000
3000
4000
5000 FEET
0
.5
1 KILOMETER
CONTOUR INTERVAL 10 FEET
center:
41°52'51" / 73°02'56"

Station Code: C

Firing solution 3:

Which knot is two half hitches?

Station Code: A

Firing solution 6:

What is the sixth point of the Scout Law?

A-Kind
B-Thrifty
C-Courteous
D-Obedient

Station Code: B

Firing solutions 8 & 9:

Identify the markers on the map that point to . . .

-The Scale
-A Contour Line

Station Code: D

Firing solutions 8 & 9:

Identify the markers on the map that point to . . .

-A road
-The magnetic declination indicator

Station Code: D

Firing solution 3:

Which knot is a clove hitch?

Station Code: D

Firing solution 6:

What is the ninth point of the Scout Law?

A-Kind
B-Thrifty
C-Courteous
D-Obedient